NAME: _____

PARTICIPANT NUMBER:_____

2009 Junior Hippology ID's ANSWER KEY

Carefully read each of the following questions, and enter the correct answer on your scantron sheet. **Please completely fill in the space of your preferred answer on your scantron and circle your answer on this exam using a No. 2 pencil.** Please make sure YOUR NAME and PARTICIPANT NUMBER are bubbled in correctly on your scantron and written on this exam. Good luck!

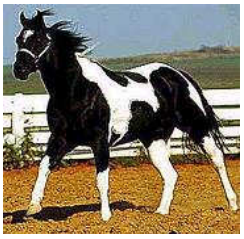

51. What color pattern does this horse exhibit?
    A. leopard
    B. overo
    C. tobiano
    D. blanket
    E. roaning

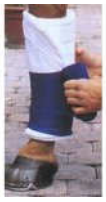

52. What kind of leg wrap is this and what is it used for?
    A. polo wrap; keeping legs warm
    B. exercise wrap; protects the leg during work
    C. standing wrap; keeps the leg from stocking up
    D. hock wrap; protects the hocks from rubs
    E. eventing wrap; protects the front legs during eventing

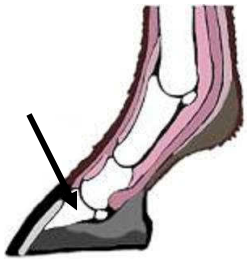

53. What is the name of this bone in the horse's hoof?
    A. long pastern bone
    B. short pastern bone
    C. cannon bone
    D. sesmoid bone
    E. coffin bone

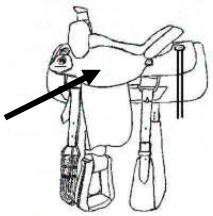

54. Name this part of the western saddle.
    A. skirt
    B. fender
    C. seat jockey
    D. swell
    E. cantle

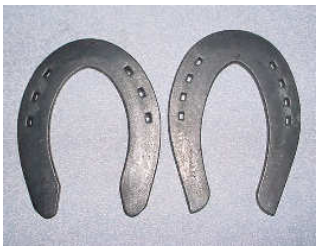

55. What type of performance class would these shoes be used in?
    A. western pleasure
    B. western riding
    C. heading and heeling
    D. reining
    E. horsemanship

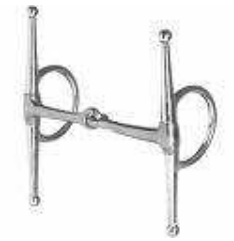

56.

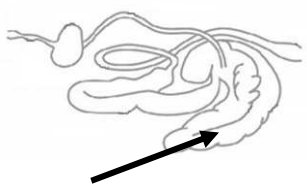

What type of bit is this?
    A. full cheek snaffle bit
    B. eggbutt snaffle bit
    C. loose ring snaffle bit
    D. dee ring snaffle bit
    E. french link snaffle bit

57.

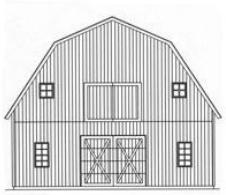

Identify this digestive tract organ.
    A. stomach
    B. small intestine
    C. esophagus
    D. cecum
    E. rectum

58.

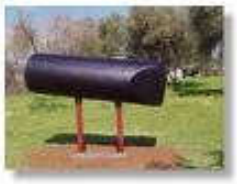

What type of barn design is this?
    A. monitor
    B. shed row
    C. gambrel
    D. run in
    E. pole

59.

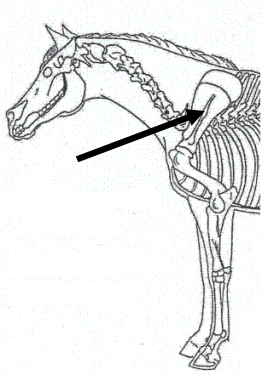

What is this piece of equipment called?
    A. dummy mare
    B. breeding phantom
    C. mounting block
    D. breeding stand
    E. teasing wall

60.

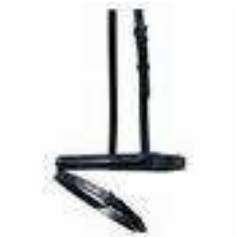

Identify this skeletal bone.
    A. vertebrae
    B. scapula
    C. humerus
    D. phalanx
    E. sternum

61.

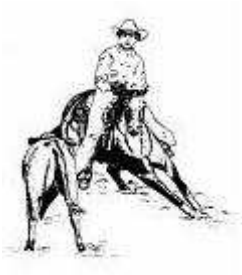

Identify this piece of equipment.
    A. figure-eight cavesson
    B. tiedown cavesson
    C. clincher cavesson
    D. tack cavesson
    E. flash cavesson

62.

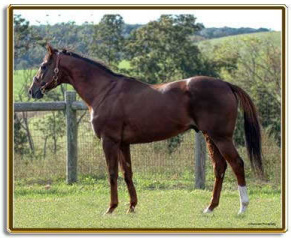

What is this performance class called?
    A. cutting
    B. heading
    C. heeling
    D. roping
    E. dogging

63.

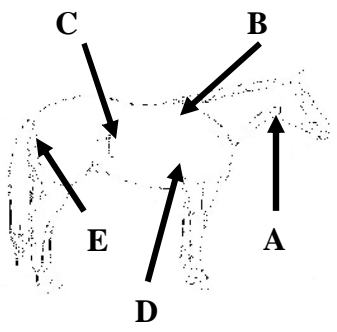

Identify the breed.
    A. Morgan
    B. Tennessee Walking Horse
    C. Thoroughbred
    D. Suffolk Punch
    E. Saddlebred

64.

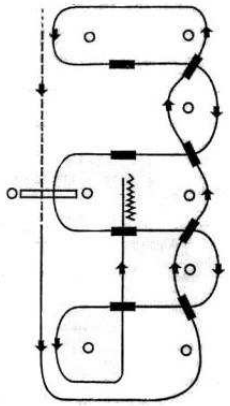

Where is the correct location for determining heart rate?

A
B
C
D
E

65.

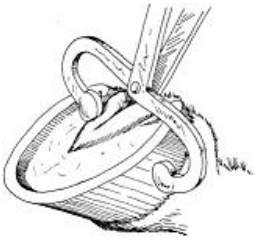

Which of the following classes would this pattern be used for?

A. showmanship
B. western riding
C. reining
D. horsemanship
E. hunter hack

66.

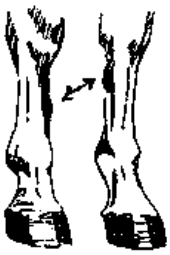

Identify this piece of equipment.

A. hoof testers
B. hoof rasp
C. hoof nippers
D. shoe clinchers
E. alligator clinchers

67.

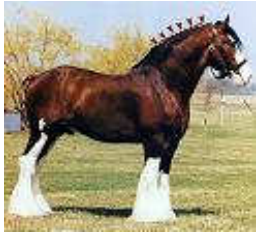

Name this blemish.

A. bog spavin
B. ring bone
C. curb
D. throughpin
E. splint

68.

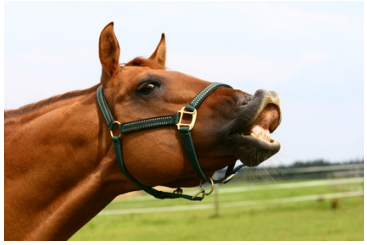

Identify the breed
    A. Suffolk Punch
    B. Percheron
    C. Belgian Draft
    D. Clydesdale
    E. American Cream Draft

69.

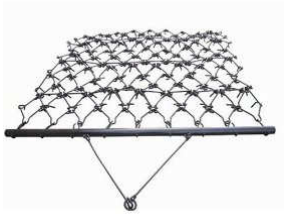

What is this horse doing?
    A. yawning
    B. breathing
    C. exhibiting the Flehman response
    D. exhibiting the suckling reflex
    E. biting

70.

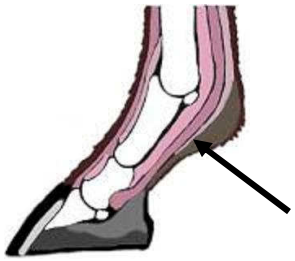

What is this piece of equipment used for?
    A. dragging arenas to "fluff" and smooth footing
    B. reseed pastures
    C. break up manure clumps in pastures
    D. answers B & C
    E. all of the above

71.

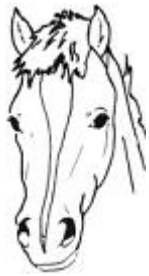

Identify this structure.
    A. deltoid
    B. deep digital flexor tendon
    C. latissimus dorsi
    D. femoral biceps
    E. external abdominal oblique

72.

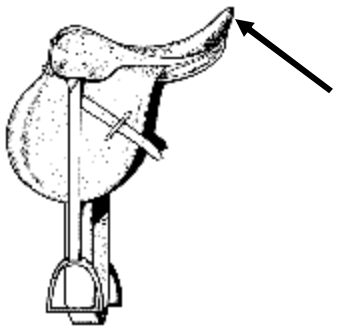

What face markings does this horse exhibit?
    A. star, stripe, snip
    B. star and blaze
    C. bald face
    D. stripe only
    E. blaze

73.

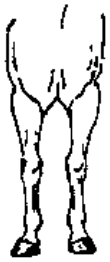

Identify this part of the English saddle.
    A. pommel
    B. stirrup
    C. cantle
    D. skirt
    E. waist

74.

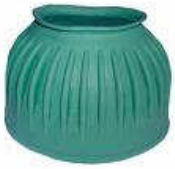

Name this structural defect.
    A. pigeon-toed
    B. buck-kneed
    C. bandy-legged
    D. splay-footed
    E. cow-hocked

75. Name this piece of equipment.
    A. splint boot
    B. ankle boot
    C. bell boot
    D. skid boot
    E. sport boot

Congratulations! You have completed the 2009 Junior Hippology IDs. Please **double check your answers.** MAKE SURE YOUR NAME and PARTICIPANT NUMBER are written on this exam and are BUBBLED IN CORRECTLY on your scantron before turning everything in!